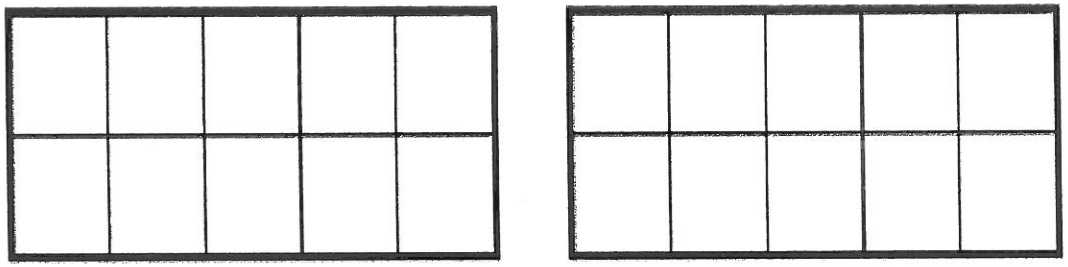

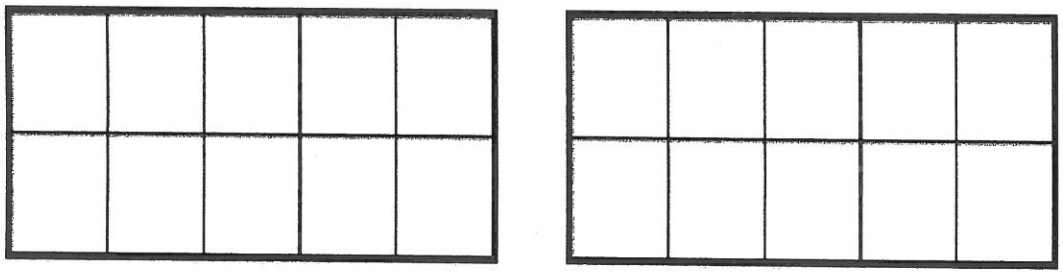

10 + ☐ → ☐

- 8 → - 8

☐ + ☐ → ☐

Take away 8 – carole fullerton 2012

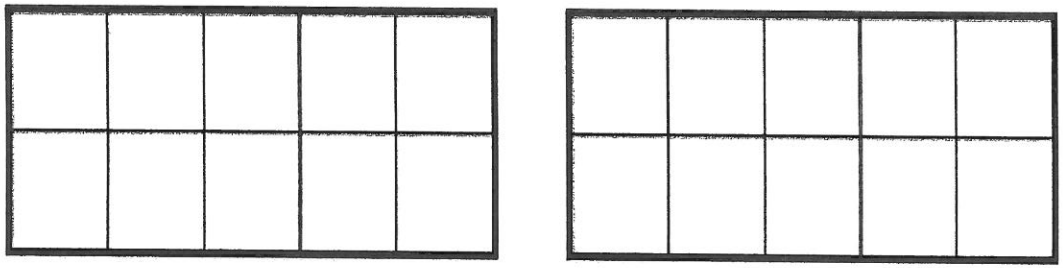

$$10 + \square \rightarrow \square$$

$$-9 \rightarrow -9$$

$$\square + \square \rightarrow \square$$

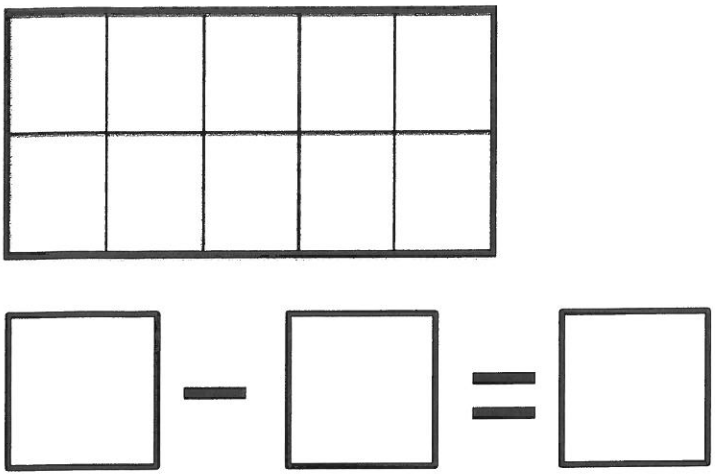

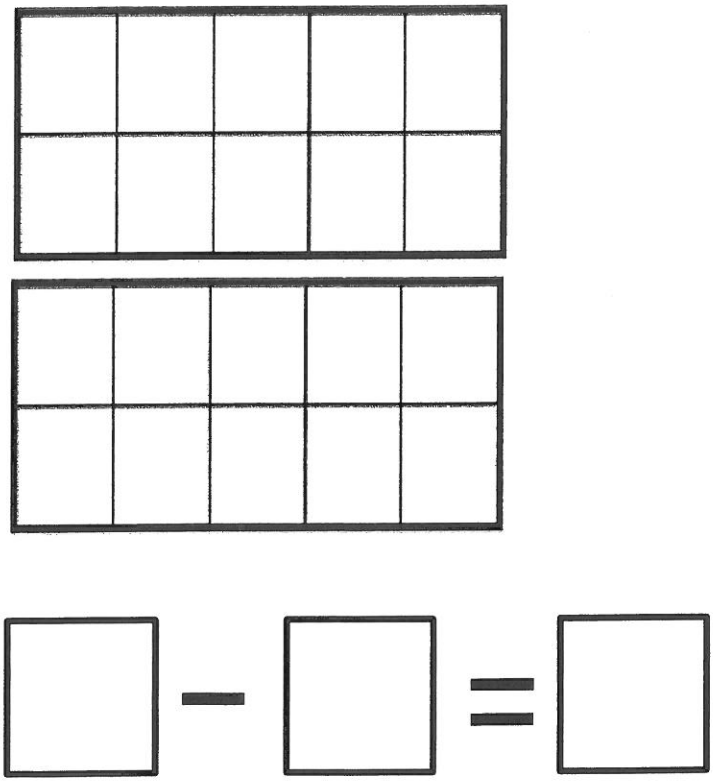

$$10 + \square \rightarrow \square$$

$$-10 \qquad\qquad -10$$

$$\rightarrow$$

$$\square + \square \rightarrow \square$$